Count These Things

Count each of these things and write in the number.

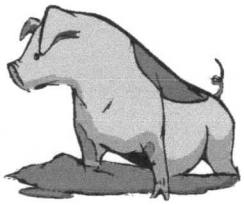

_____

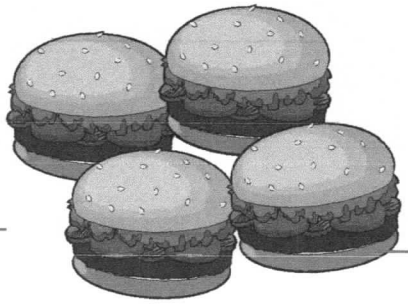

_____

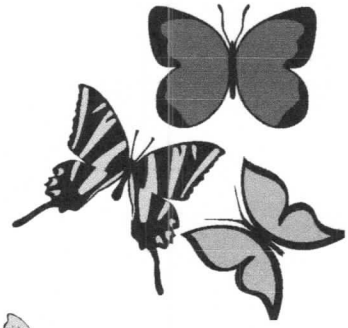

_____

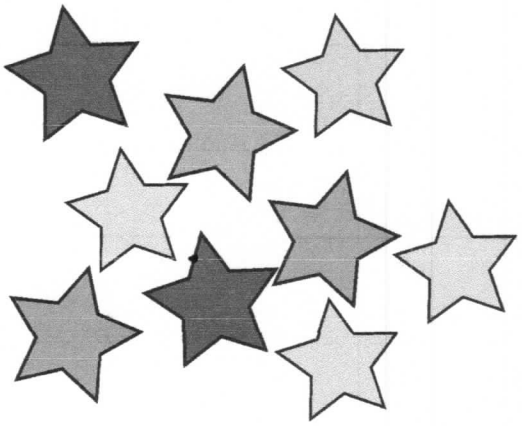

_____

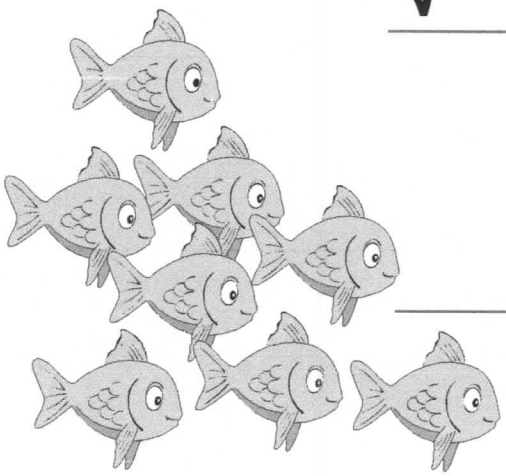

_____

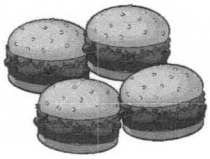

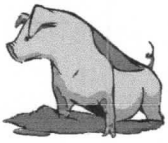

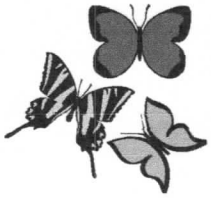

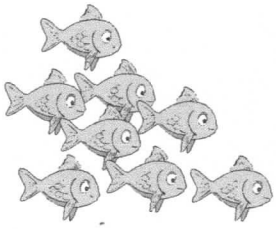

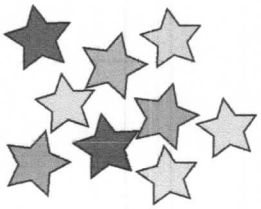

Now draw a line from each of these things to their number below them.

1 2 3 4 5 6 7 8 9

education.com Copyright © 2012-2013 by Education.com